Wednesday

1. Write the number that comes between 4 and 6. ____

2. How many? ____

3. How much? ____ c

4. Colour the squares blue.

5. How many sides has a square? ____ ←

6. Count. Add. Write.

____ + ____ = ____

7. Fill in the missing numbers.

1, 2, ____, ____, ____

8. Colour the widest tree trunk red.

(a) (b) (c)

Count. Add. Write.

9.

____ + ____ = ____

10.

____ + ____ = ____

/10

Thursday

1. Count the rings. ____

2. Write the number that comes between 3 and 5. ____

3. Match. winter • summer •

4. Fill in the missing numbers.

1, ____, 3, ____, 5, 6

5. How many sides has a triangle? ____ ←

6. Colour the wider door blue.

(a) (b)

7. Write the numeral five. ____

8. Count. Add. Write.

____ + ____ = ____

SHOP 4c 7c 5c

Write ✗ or ✓.

9. I have 2c.
I can buy a comb. ____

10. I have 5c.
I can buy a ruler. ____

/10

See page 72 for test.