
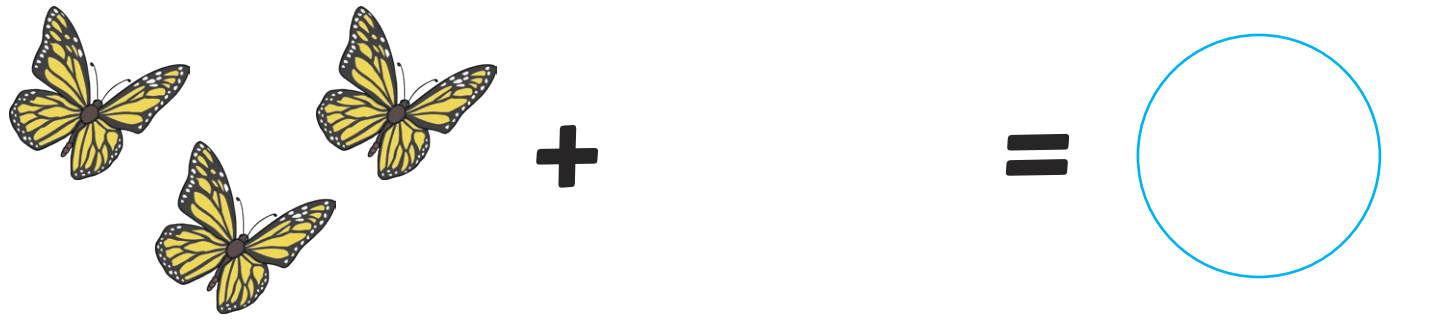


# Minibeast Addition


Write the answers in the circles.




1 ladybug + 4 ladybugs =




3 butterflies + 2 butterflies =



2 beetles + 1 beetle =


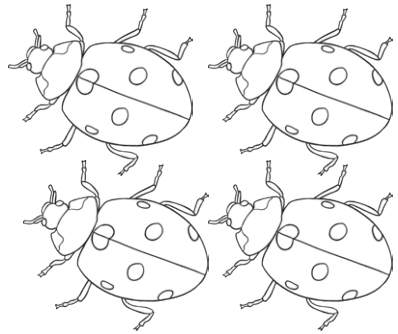



2 snails + 3 snails =





1 bee + 1 bee =



# Answers

 $+$  $=$ 

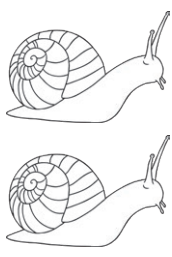
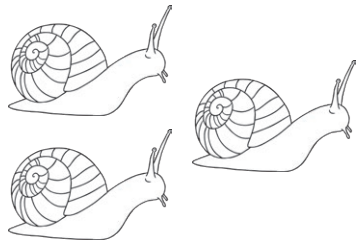

1 + 4 = 5

 $+$  $=$ 



3 + 0 = 3

$+$  $=$ 

0 + 2 = 2

 $+$  $=$ 

2 + 3 = 5

$+$  $=$ 

0 + 1 = 1